AP® Physics B
2006 Free-Response Questions
Form B

The College Board: Connecting Students to College Success

The College Board is a not-for-profit membership association whose mission is to connect students to college success and opportunity. Founded in 1900, the association is composed of more than 5,000 schools, colleges, universities, and other educational organizations. Each year, the College Board serves seven million students and their parents, 23,000 high schools, and 3,500 colleges through major programs and services in college admissions, guidance, assessment, financial aid, enrollment, and teaching and learning. Among its best-known programs are the SAT®, the PSAT/NMSQT®, and the Advanced Placement Program® (AP®). The College Board is committed to the principles of excellence and equity, and that commitment is embodied in all of its programs, services, activities, and concerns.

© 2006 The College Board. All rights reserved. College Board, AP Central, APCD, Advanced Placement Program, AP, AP Vertical Teams, Pre-AP, SAT, and the acorn logo are registered trademarks of the College Board. Admitted Class Evaluation Service, CollegeEd, connect to college success, MyRoad, SAT Professional Development, SAT Readiness Program, and Setting the Cornerstones are trademarks owned by the College Board. PSAT/NMSQT is a registered trademark of the College Board and National Merit Scholarship Corporation. All other products and services may be trademarks of their respective owners. Permission to use copyrighted College Board materials may be requested online at: www.collegeboard.com/inquiry/cbpermit.html.

Visit the College Board on the Web: www.collegeboard.com.
AP Central is the official online home for the AP Program: apcentral.collegeboard.com.

TABLE OF INFORMATION FOR 2006 and 2007

CONSTANTS AND CONVERSION FACTORS

1 unified atomic mass unit,	$1\text{ u} = 1.66\times10^{-27}\text{ kg}$
	$= 931\text{ MeV}/c^2$
Proton mass,	$m_p = 1.67\times10^{-27}\text{ kg}$
Neutron mass,	$m_n = 1.67\times10^{-27}\text{ kg}$
Electron mass,	$m_e = 9.11\times10^{-31}\text{ kg}$
Electron charge magnitude,	$e = 1.60\times10^{-19}\text{ C}$
Avogadro's number,	$N_0 = 6.02\times10^{23}\text{ mol}^{-1}$
Universal gas constant,	$R = 8.31\text{ J/(mol•K)}$
Boltzmann's constant,	$k_B = 1.38\times10^{-23}\text{ J/K}$
Speed of light,	$c = 3.00\times10^{8}\text{ m/s}$
Planck's constant,	$h = 6.63\times10^{-34}\text{ J•s}$
	$= 4.14\times10^{-15}\text{ eV•s}$
	$hc = 1.99\times10^{-25}\text{ J•m}$
	$= 1.24\times10^{3}\text{ eV•nm}$
Vacuum permittivity,	$\epsilon_0 = 8.85\times10^{-12}\text{ C}^2/\text{N•m}^2$
Coulomb's law constant,	$k = 1/4\pi\epsilon_0 = 9.0\times10^{9}\text{ N•m}^2/\text{C}^2$
Vacuum permeability,	$\mu_0 = 4\pi\times10^{-7}\text{ (T•m)/A}$
Magnetic constant,	$k' = \mu_0/4\pi = 10^{-7}\text{ (T}\cdot\text{m)/A}$
Universal gravitational constant,	$G = 6.67\times10^{-11}\text{ m}^3/\text{kg•s}^2$
Acceleration due to gravity at Earth's surface,	$g = 9.8\text{ m/s}^2$
1 atmosphere pressure,	$1\text{ atm} = 1.0\times10^{5}\text{ N/m}^2$
	$= 1.0\times10^{5}\text{ Pa}$
1 electron volt,	$1\text{ eV} = 1.60\times10^{-19}\text{ J}$

UNITS

Name	Symbol
meter	m
kilogram	kg
second	s
ampere	A
kelvin	K
mole	mol
hertz	Hz
newton	N
pascal	Pa
joule	J
watt	W
coulomb	C
volt	V
ohm	Ω
henry	H
farad	F
tesla	T
degree Celsius	°C
electron-volt	eV

PREFIXES

Factor	Prefix	Symbol
10^9	giga	G
10^6	mega	M
10^3	kilo	k
10^{-2}	centi	c
10^{-3}	milli	m
10^{-6}	micro	μ
10^{-9}	nano	n
10^{-12}	pico	p

VALUES OF TRIGONOMETRIC FUNCTIONS FOR COMMON ANGLES

θ	sin θ	cos θ	tan θ
0°	0	1	0
30°	1/2	$\sqrt{3}/2$	$\sqrt{3}/3$
37°	3/5	4/5	3/4
45°	$\sqrt{2}/2$	$\sqrt{2}/2$	1
53°	4/5	3/5	4/3
60°	$\sqrt{3}/2$	1/2	$\sqrt{3}$
90°	1	0	∞

The following conventions are used in this examination.

I. Unless otherwise stated, the frame of reference of any problem is assumed to be inertial.
II. The direction of any electric current is the direction of flow of positive charge (conventional current).
III. For any isolated electric charge, the electric potential is defined as zero at an infinite distance from the charge.
IV. For mechanics and thermodynamics equations, *W* represents the work done <u>on</u> a system.

ADVANCED PLACEMENT PHYSICS B EQUATIONS FOR 2006 and 2007

NEWTONIAN MECHANICS

$\upsilon = \upsilon_0 + at$

$x = x_0 + \upsilon_0 t + \frac{1}{2}at^2$

$\upsilon^2 = \upsilon_0^2 + 2a(x - x_0)$

$\sum \mathbf{F} = \mathbf{F}_{net} = m\mathbf{a}$

$F_{fric} \le \mu N$

$a_c = \frac{\upsilon^2}{r}$

$\tau = rF \sin\theta$

$\mathbf{p} = m\mathbf{v}$

$\mathbf{J} = \mathbf{F}\Delta t = \Delta\mathbf{p}$

$K = \frac{1}{2}m\upsilon^2$

$\Delta U_g = mgh$

$W = F\Delta r \cos\theta$

$P_{avg} = \frac{W}{\Delta t}$

$P = F\upsilon\cos\theta$

$\mathbf{F}_s = -k\mathbf{x}$

$U_s = \frac{1}{2}kx^2$

$T_s = 2\pi\sqrt{\frac{m}{k}}$

$T_p = 2\pi\sqrt{\frac{\ell}{g}}$

$T = \frac{1}{f}$

$F_G = -\frac{Gm_1m_2}{r^2}$

$U_G = -\frac{Gm_1m_2}{r}$

a = acceleration
F = force
f = frequency
h = height
J = impulse
K = kinetic energy
k = spring constant
ℓ = length
m = mass
N = normal force
P = power
p = momentum
r = radius or distance
$\mathbf{r}$ = position vector
T = period
t = time
U = potential energy
υ = velocity or speed
W = work done on a system
x = position
μ = coefficient of friction
θ = angle
τ = torque

ELECTRICITY AND MAGNETISM

$F = \frac{1}{4\pi\epsilon_0}\frac{q_1q_2}{r^2}$

$\mathbf{E} = \frac{\mathbf{F}}{q}$

$U_E = qV = \frac{1}{4\pi\epsilon_0}\frac{q_1q_2}{r}$

$E_{avg} = -\frac{V}{d}$

$V = \frac{1}{4\pi\epsilon_0}\sum_i \frac{q_i}{r_i}$

$C = \frac{Q}{V}$

$C = \frac{\epsilon_0 A}{d}$

$U_c = \frac{1}{2}QV = \frac{1}{2}CV^2$

$I_{avg} = \frac{\Delta Q}{\Delta t}$

$R = \frac{\rho\ell}{A}$

$V = IR$

$P = IV$

$C_p = \sum_i C_i$

$\frac{1}{C_s} = \sum_i \frac{1}{C_i}$

$R_s = \sum_i R_i$

$\frac{1}{R_p} = \sum_i \frac{1}{R_i}$

$F_B = q\upsilon B \sin\theta$

$F_B = BI\ell \sin\theta$

$B = \frac{\mu_0}{2\pi}\frac{I}{r}$

$\phi_m = BA\cos\theta$

$\mathcal{E}_{avg} = -\frac{\Delta\phi_m}{\Delta t}$

$\mathcal{E} = B\ell\upsilon$

A = area
B = magnetic field
C = capacitance
d = distance
E = electric field
$\mathcal{E}$ = emf
F = force
I = current
ℓ = length
P = power
Q = charge
q = point charge
R = resistance
r = distance
t = time
U = potential (stored) energy
V = electric potential or potential difference
υ = velocity or speed
ρ = resistivity
ϕ_m = magnetic flux

ADVANCED PLACEMENT PHYSICS B EQUATIONS FOR 2006 and 2007

FLUID MECHANICS AND THERMAL PHYSICS

$P = P_0 + \rho g h$

$F_{buoy} = \rho V g$

$A_1 v_1 = A_2 v_2$

$P + \rho g y + \frac{1}{2}\rho v^2 = \text{const.}$

$\Delta \ell = \alpha \ell_0 \Delta T$

$H = \frac{kA\Delta T}{L}$

$P = \frac{F}{A}$

$PV = nRT = Nk_BT$

$K_{avg} = \frac{3}{2}k_BT$

$v_{rms} = \sqrt{\frac{3RT}{M}} = \sqrt{\frac{3k_BT}{\mu}}$

$W = -P\Delta V$

$\Delta U = Q + W$

$e = \left|\frac{W}{Q_H}\right|$

$e_c = \frac{T_H - T_C}{T_H}$

A = area
e = efficiency
F = force
h = depth
H = rate of heat transfer
k = thermal conductivity
K_{avg} = average molecular kinetic energy
ℓ = length
L = thickness
M = molar mass
n = number of moles
N = number of molecules
P = pressure
Q = heat transferred to a system
T = temperature
U = internal energy
V = volume
v = velocity or speed
v_{rms} = root-mean-square velocity
W = work done on a system
y = height
α = coefficient of linear expansion
μ = mass of molecule
ρ = density

ATOMIC AND NUCLEAR PHYSICS

$E = hf = pc$

$K_{\max} = hf - \phi$

$\lambda = \frac{h}{p}$

$\Delta E = (\Delta m)c^2$

E = energy
f = frequency
K = kinetic energy
m = mass
p = momentum
λ = wavelength
ϕ = work function

WAVES AND OPTICS

$v = f\lambda$

$n = \frac{c}{v}$

$n_1 \sin\theta_1 = n_2 \sin\theta_2$

$\sin\theta_c = \frac{n_2}{n_1}$

$\frac{1}{s_i} + \frac{1}{s_0} = \frac{1}{f}$

$M = \frac{h_i}{h_0} = -\frac{s_i}{s_0}$

$f = \frac{R}{2}$

$d\sin\theta = m\lambda$

$x_m \sim \frac{m\lambda L}{d}$

d = separation
f = frequency or focal length
h = height
L = distance
M = magnification
m = an integer
n = index of refraction
R = radius of curvature
s = distance
v = speed
x = position
λ = wavelength
θ = angle

GEOMETRY AND TRIGONOMETRY

Rectangle
$A = bh$
Triangle
$A = \frac{1}{2}bh$
Circle
$A = \pi r^2$
$C = 2\pi r$
Parallelepiped
$V = \ell w h$
Cylinder
$V = \pi r^2 \ell$
$S = 2\pi r\ell + 2\pi r^2$
Sphere
$V = \frac{4}{3}\pi r^3$
$S = 4\pi r^2$

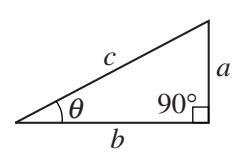

Right Triangle
$a^2 + b^2 = c^2$
$\sin\theta = \frac{a}{c}$
$\cos\theta = \frac{b}{c}$
$\tan\theta = \frac{a}{b}$

A = area
C = circumference
V = volume
S = surface area
b = base
h = height
ℓ = length
w = width
r = radius

PHYSICS B
SECTION II
Time—90 minutes
6 Questions

Directions: Answer all six questions, which are weighted according to the points indicated. The suggested time is about 17 minutes for answering each of questions 1-4, and about 11 minutes for answering each of questions 5-6. The parts within a question may not have equal weight. Show all your work in the goldenrod booklet in the spaces provided after each part, NOT in this lavender insert.

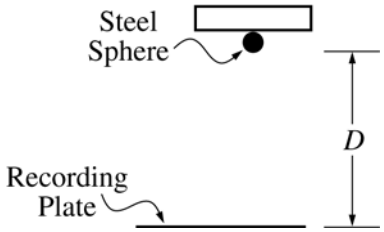

1. (15 points)

A student wishing to determine experimentally the acceleration g due to gravity has an apparatus that holds a small steel sphere above a recording plate, as shown above. When the sphere is released, a timer automatically begins recording the time of fall. The timer automatically stops when the sphere strikes the recording plate. The student measures the time of fall for different values of the distance D shown above and records the data in the table below. These data points are also plotted on the graph.

Distance of Fall (m)	0.10	0.50	1.00	1.70	2.00
Time of Fall (s)	0.14	0.32	0.46	0.59	0.63

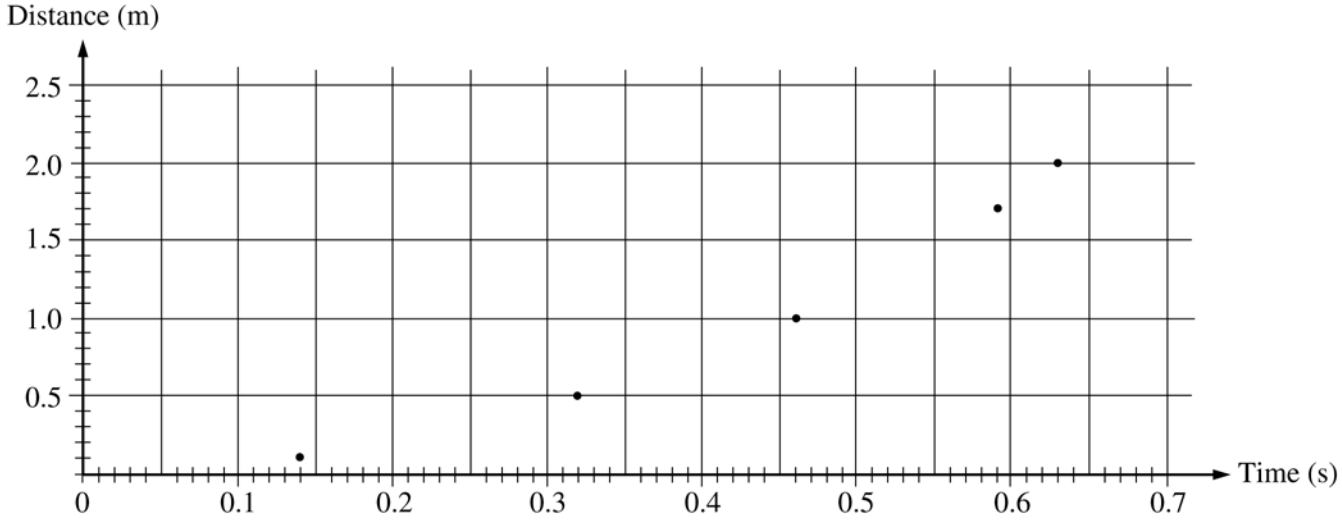

(a) On the grid above, sketch the smooth curve that best represents the student's data.

© 2006 The College Board. All rights reserved.
Visit apcentral.collegeboard.com (for AP professionals) and www.collegeboard.com/apstudents (for students and parents).

The student can use these data for distance D and time t to produce a second graph from which the acceleration g due to gravity can be determined.

(b) If only the variables D and t are used, what quantities should the student graph in order to produce a linear relationship between the two quantities?

(c)

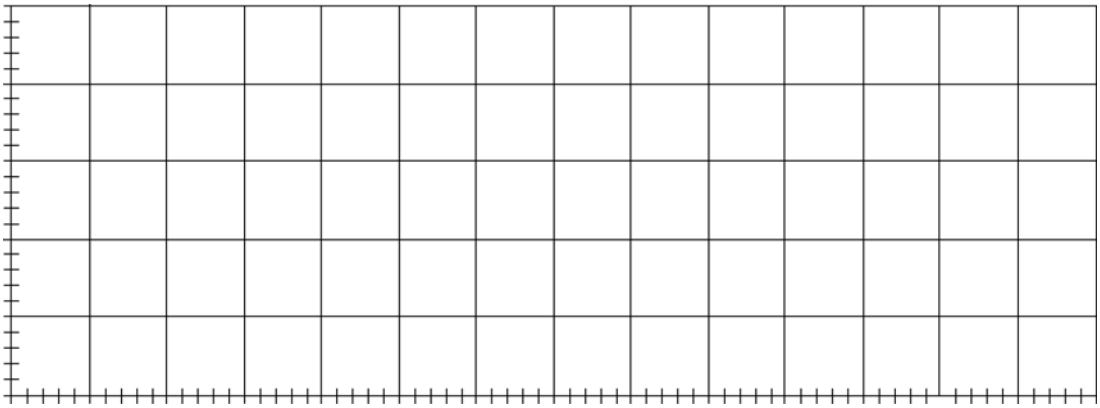

On the grid below, plot the data points for the quantities you have identified in part (b), and sketch the best straight-line fit to the points. Label your axes and show the scale that you have chosen for the graph.

(d) Using the slope of your graph in part (c), calculate the acceleration g due to gravity in this experiment.

(e) State one way in which the student could improve the accuracy of the results if the experiment were to be performed again. Explain why this would improve the accuracy.

© 2006 The College Board. All rights reserved.
Visit apcentral.collegeboard.com (for AP professionals) and www.collegeboard.com/apstudents (for students and parents).

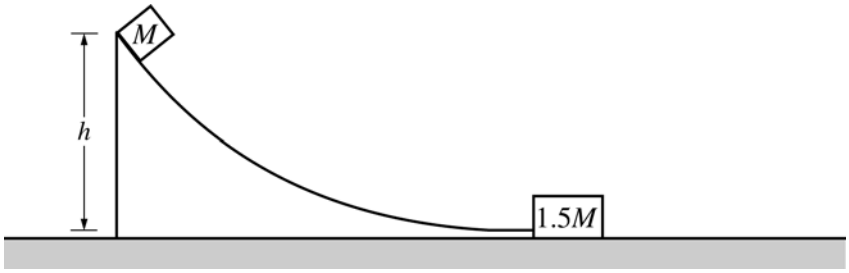

2. (15 points)

A small block of mass M is released from rest at the top of the curved frictionless ramp shown above. The block slides down the ramp and is moving with a speed $3.5v_0$ when it collides with a larger block of mass $1.5M$ at rest at the bottom of the incline. The larger block moves to the right at a speed $2v_0$ immediately after the collision. Express your answers to the following questions in terms of the given quantities and fundamental constants.

(a) Determine the height h of the ramp from which the small block was released.

(b) Determine the speed of the small block after the collision.

(c) The larger block slides a distance D before coming to rest. Determine the value of the coefficient of kinetic friction μ between the larger block and the surface on which it slides.

(d) Indicate whether the collision between the two blocks is elastic or inelastic. Justify your answer.

© 2006 The College Board. All rights reserved.
Visit apcentral.collegeboard.com (for AP professionals) and www.collegeboard.com/apstudents (for students and parents).

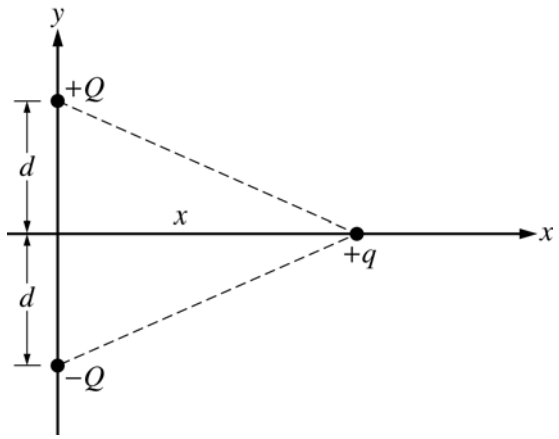

3. (15 points)

Three electric charges are arranged on an x-y coordinate system, as shown above. Express all algebraic answers to the following parts in terms of Q, q, x, d, and fundamental constants.

(a) On the diagram, draw vectors representing the forces F_1 and F_2 exerted on the $+q$ charge by the $+Q$ and $-Q$ charges, respectively.

(b) Determine the magnitude and direction of the total electric force on the $+q$ charge.

(c) Determine the electric field (magnitude and direction) at the position of the $+q$ charge due to the other two charges.

(d) Calculate the electric potential at the position of the $+q$ charge due to the other two charges.

(e) Charge $+q$ is now moved along the positive x-axis to a very large distance from the other two charges. The magnitude of the force on the $+q$ charge at this large distance now varies as $1/x^3$. Explain why this happens.

© 2006 The College Board. All rights reserved.
Visit apcentral.collegeboard.com (for AP professionals) and www.collegeboard.com/apstudents (for students and parents).

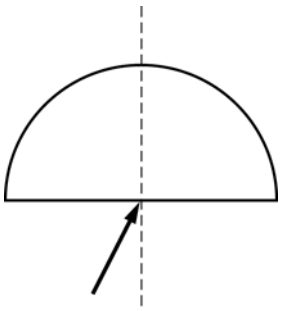

4. (15 points)

A ray of red light in air ($\lambda = 650$ nm) is incident on a semicircular block of clear plastic ($n = 1.51$ for this light), as shown above. The ray strikes the block at its center of curvature at an angle of incidence of 27°.

(a) Part of the incident ray is reflected and part is refracted at the first interface.

i. Determine the angle of reflection at the first interface. Draw and label the reflected ray on the diagram above.

ii. Determine the angle of refraction at the first interface. Draw and label the refracted ray on the diagram above.

iii. Determine the speed of the light in the plastic block.

iv. Determine the wavelength of the light in the plastic block.

(b) The source of red light is replaced with one that produces blue light ($\lambda = 450$ nm), for which the plastic has a greater index of refraction than for the red light. Qualitatively describe what happens to the reflected and refracted rays.

(c) The semicircular block is removed and the blue light is directed perpendicularly through a double slit and onto a screen. The distance between the slits is 0.15 mm. The slits are 1.4 m from the screen.

i.

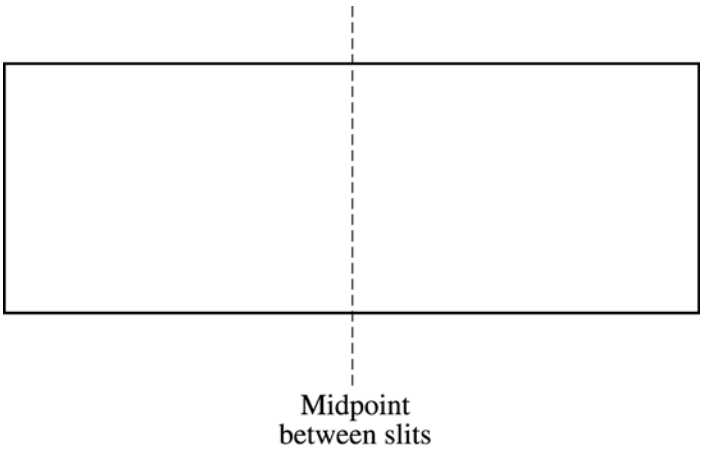

On the diagram of the screen below, sketch the pattern of light that you should expect to see.

ii. Calculate the distance between two adjacent bright fringes.

© 2006 The College Board. All rights reserved.
Visit apcentral.collegeboard.com (for AP professionals) and www.collegeboard.com/apstudents (for students and parents).

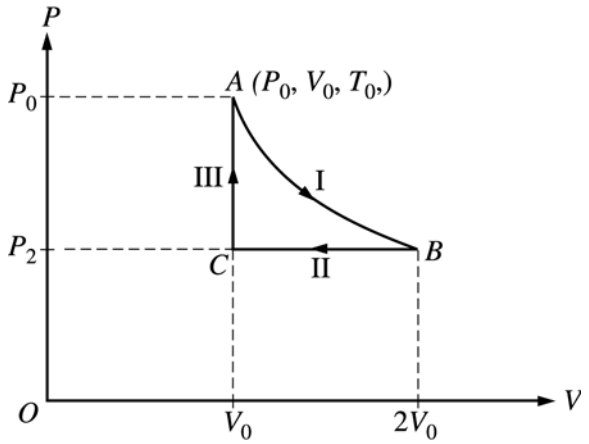

5. (10 points)

A sample of ideal gas is taken through steps I, II, and III in a closed cycle, as shown on the pressure P versus volume V diagram above, so that the gas returns to its original state. The steps in the cycle are as follows.

I. An isothermal expansion occurs from point A to point B, and the volume of the gas doubles.

II. An isobaric compression occurs from point B to point C, and the gas returns to its original volume.

III. A constant volume addition of heat occurs from point C to point A and the gas returns to its original pressure.

(a) Determine numerical values for the following ratios, justifying your answers in the spaces next to each ratio.

i. $\dfrac{P_B}{P_A} =$

ii. $\dfrac{P_C}{P_A} =$

iii. $\dfrac{T_B}{T_A} =$

iv. $\dfrac{T_C}{T_A} =$

(b) During step I, the change in internal energy is zero. Explain why.

(c) During step III, the work done on the gas is zero. Explain why.

© 2006 The College Board. All rights reserved.
Visit apcentral.collegeboard.com (for AP professionals) and www.collegeboard.com/apstudents (for students and parents).

6. (10 points)

An electron of mass m is initially moving with a constant speed v, where $v << c$. Express all algebraic answers in terms of the given quantities and fundamental constants.

(a) Determine the kinetic energy of the electron.

(b) Determine the de Broglie wavelength of the electron.

The electron encounters a particle with the same mass and opposite charge (a positron) moving with the same speed in the opposite direction. The two particles undergo a head-on collision, which results in the disappearance of both particles and the production of two photons of the same energy.

(c) Determine the energy of each photon.

(d) Determine the wavelength of each photon.

(e) Explain why there must be two photons produced instead of just one.

END OF EXAM

© 2006 The College Board. All rights reserved.
Visit apcentral.collegeboard.com (for AP professionals) and www.collegeboard.com/apstudents (for students and parents).